Teddy bears

Count the ears on the teddy bears.

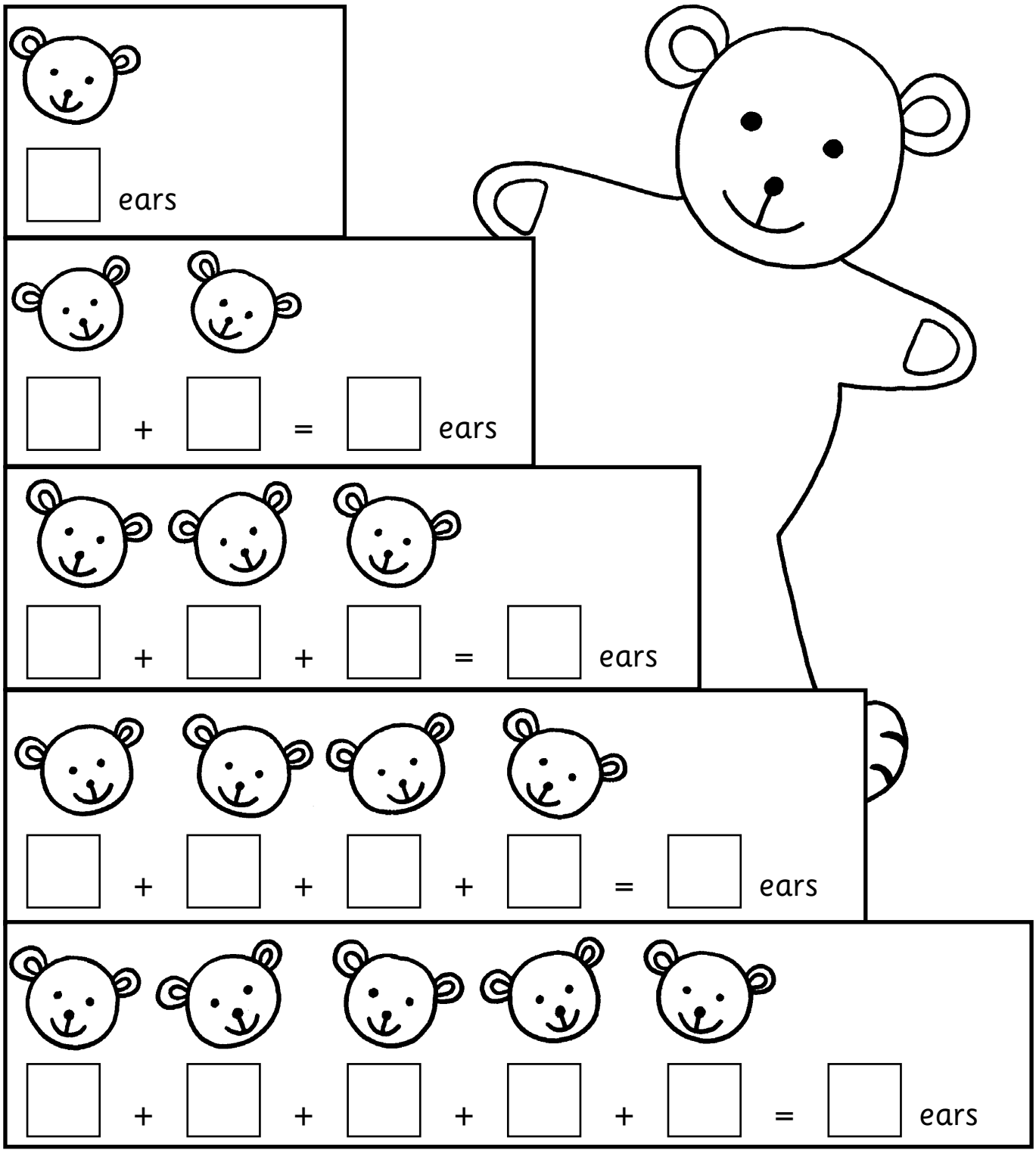

Continue this repeated addition pattern for 6, 7, 8, 9 and 10 teddy bears.

© Moira Wilson
This page may be photocopied for use in the classroom only.