Number order, 2

1	2	3	4	5	6	7	8	9	10	11	12	13	14	15	16	17	18	19	20

Write the number that is one more:

1 → 2

2 → ○

5 → ○

11 → ○

△ → ○

△ → ○

Write the number that is ten more:

1 → 11

4 → ○

6 → ○

8 → ○

△ → ○

△ → ○

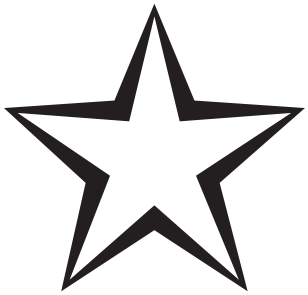

Colour the star if you know what number is ten more than 20.

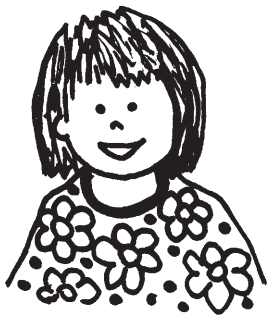

© Jean Haigh and Beryl Webber
This page may be photocopied for use by the purchasing instititution only.